1ねんせい

さくらんぼけいさん ひきざん ステップ３（３）

ねん　　くみ　なまえ

(1) 13-5=

(2) 16-9=

(3) 11-7=

(4) 14-8=

(5) 12-5=

(6) 15-6=

(7) 17-9=

(8) 12-6=

(9) 14-8=

(10) 11-4=

(11) 13-6=

(12) 18-9=

(13) 16-8=

(14) 12-3=

(15) 15-9=

(16) 11-3=

幼児・小学生・中学生向けの無料学習プリントサイト 学習プリント.com

このプリントはウェブサイトで無料ダウンロードできます　http:// 学習プリント .com